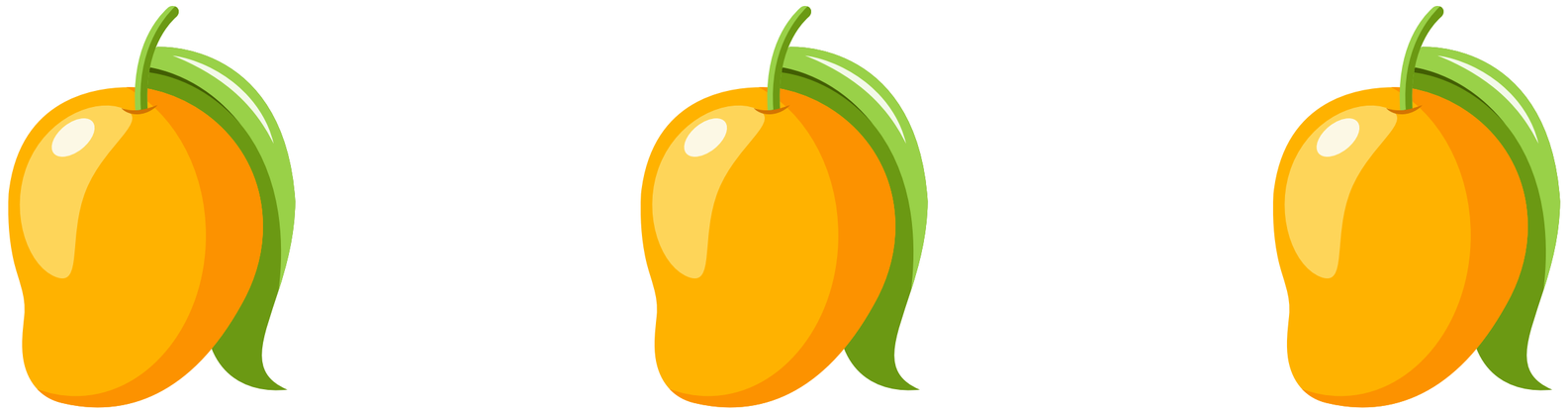

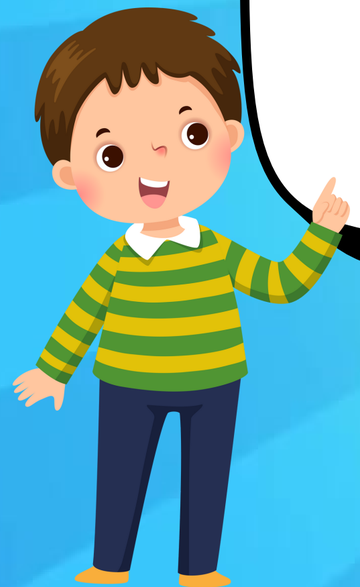

1

How many mangoes you can see?

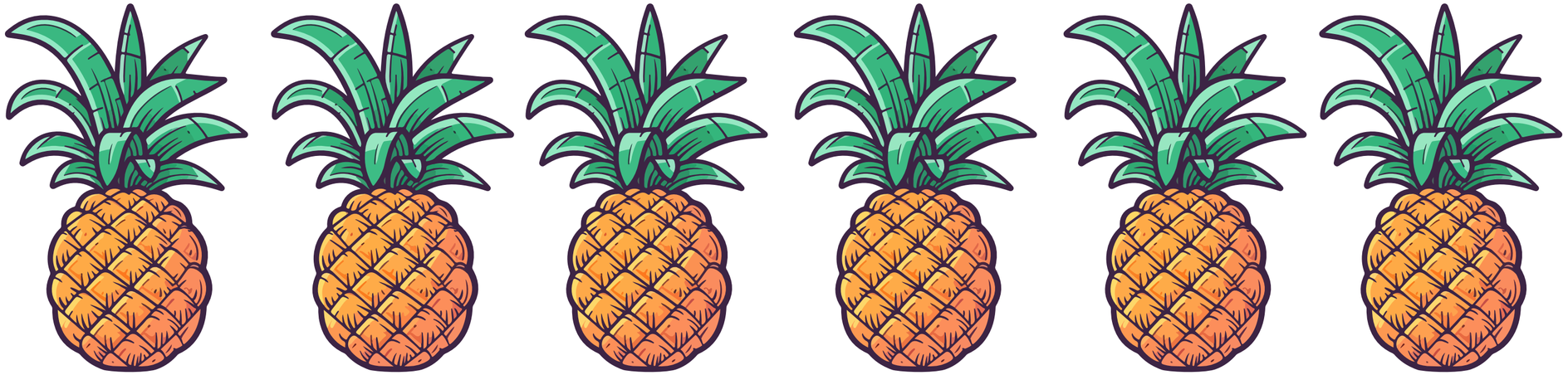

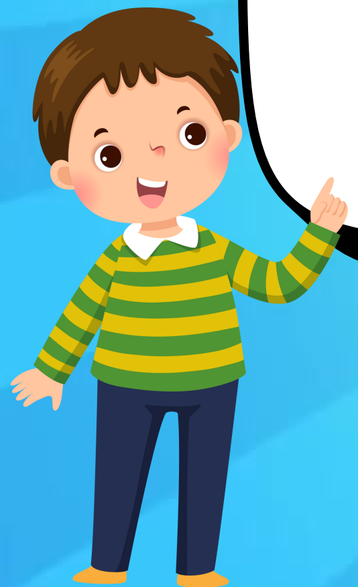

2

How many pineapples you can see?

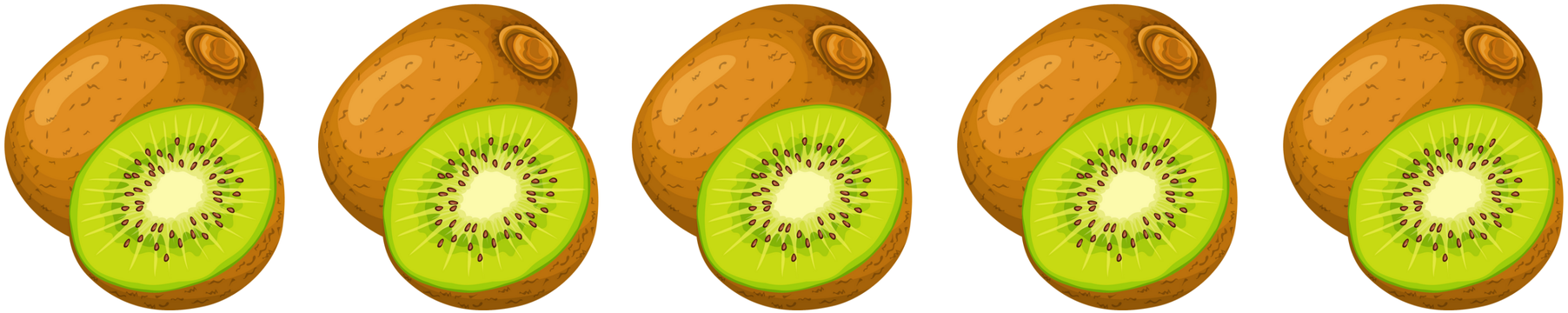

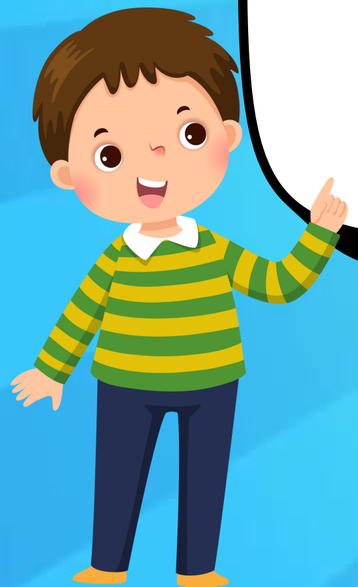

3

How many kiwis you can see?

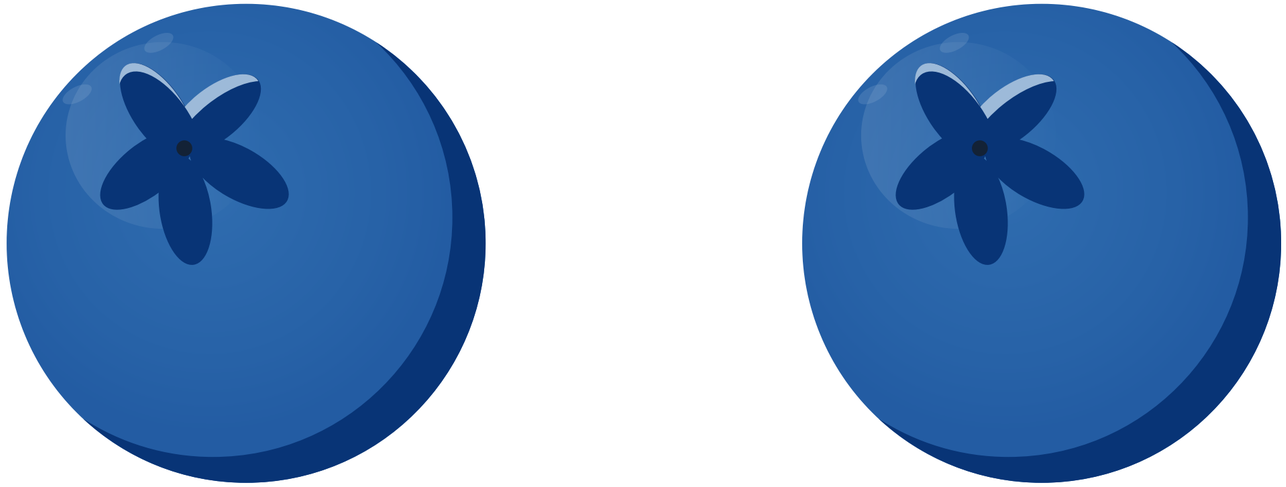

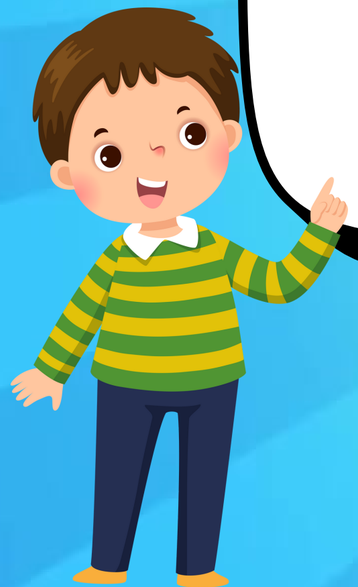

4

How many blueberries you can see?

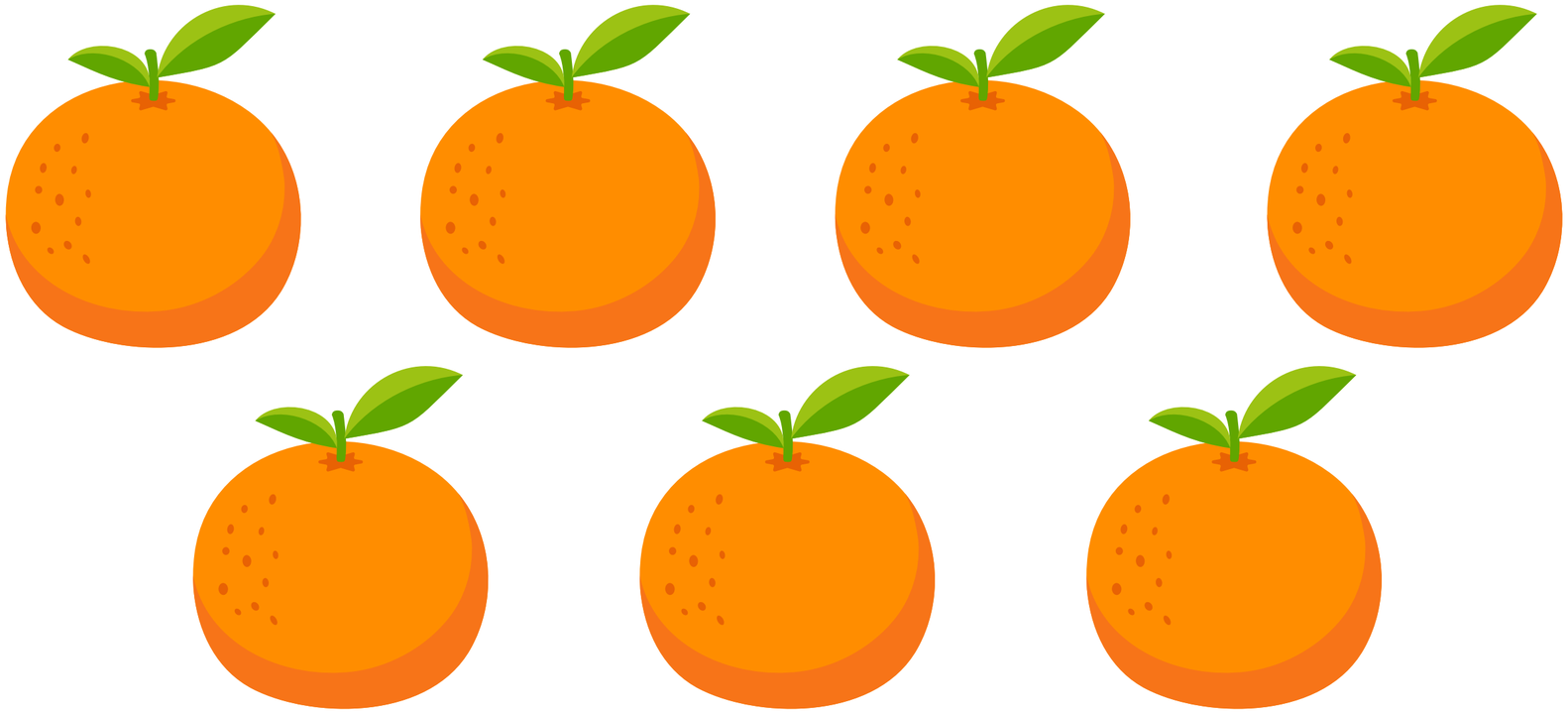

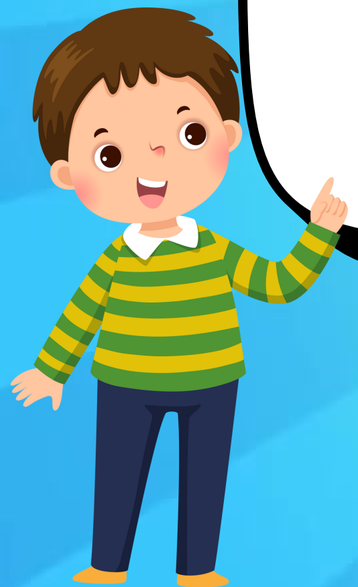

5

How many oranges you can see?

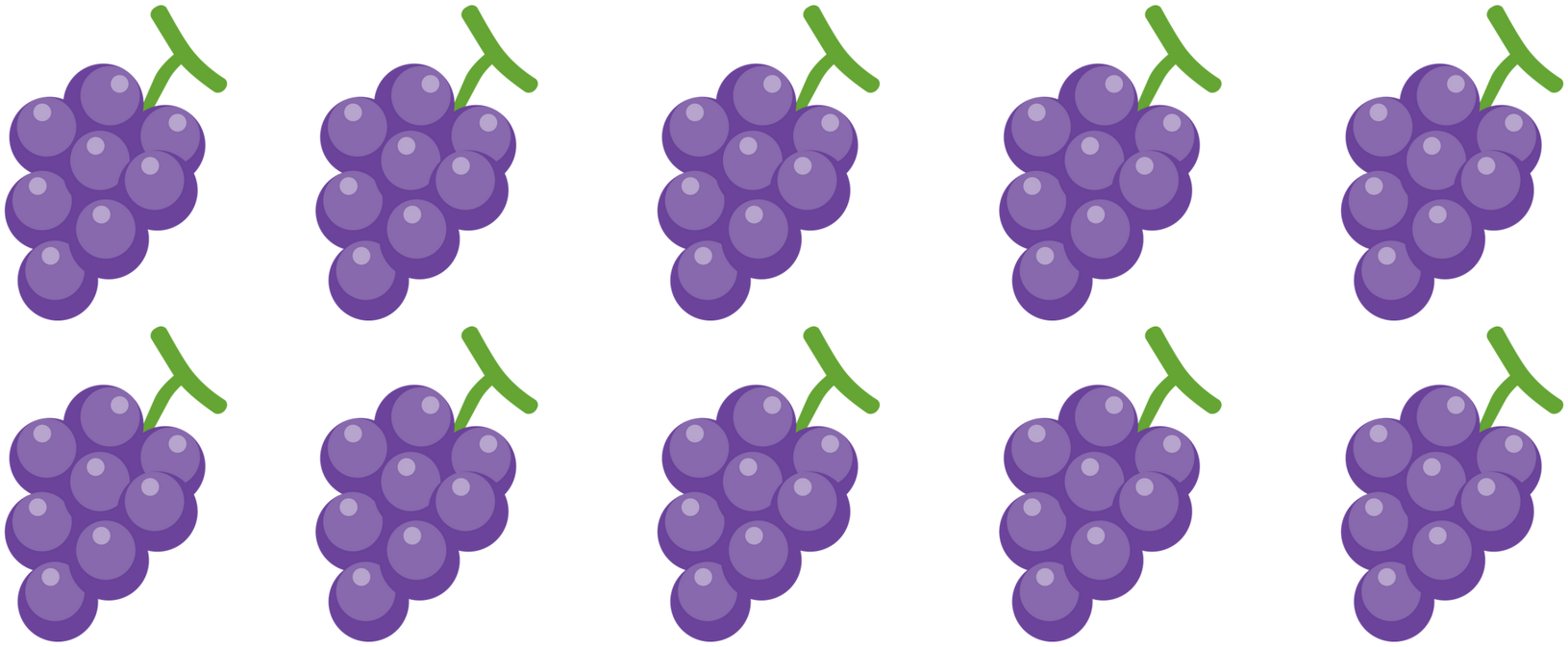

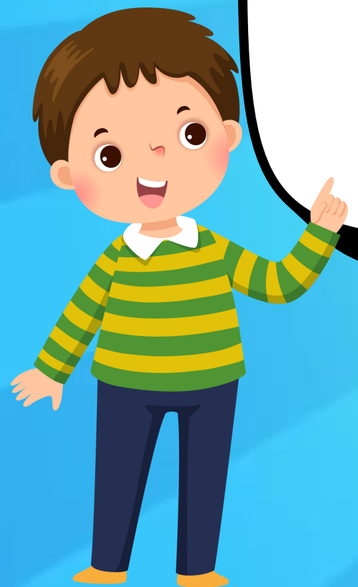

6

How many grapes you can see?

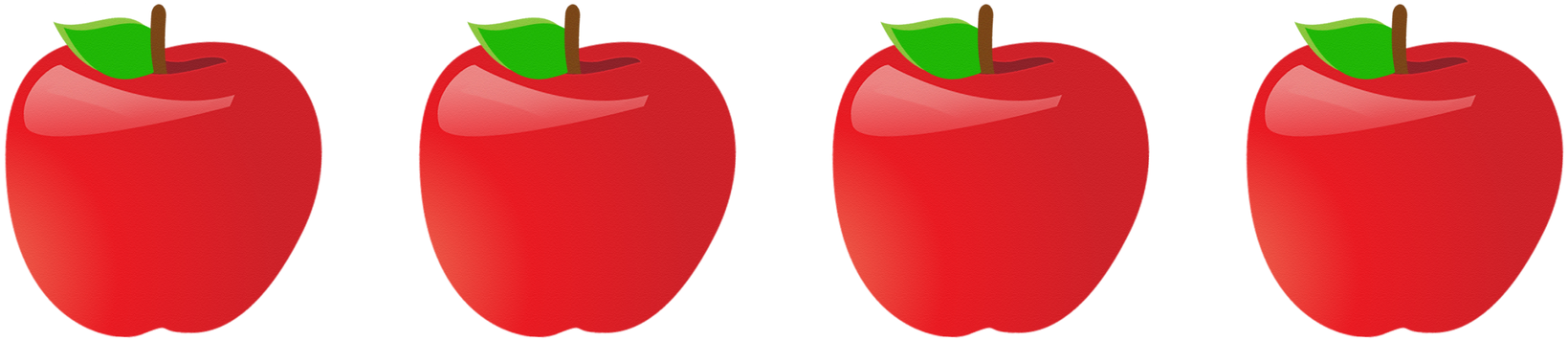

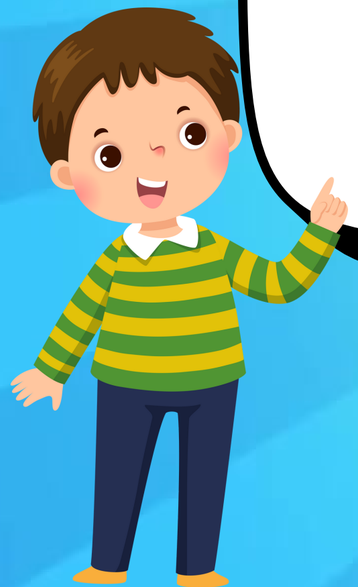

7

How many apples you can see?

8

How many strawberry you can see?

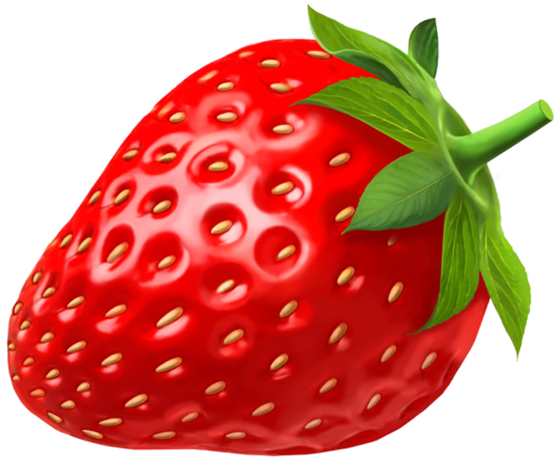

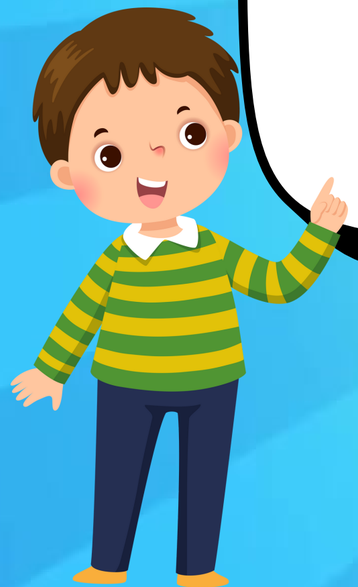

9

How many watermelons you can see?

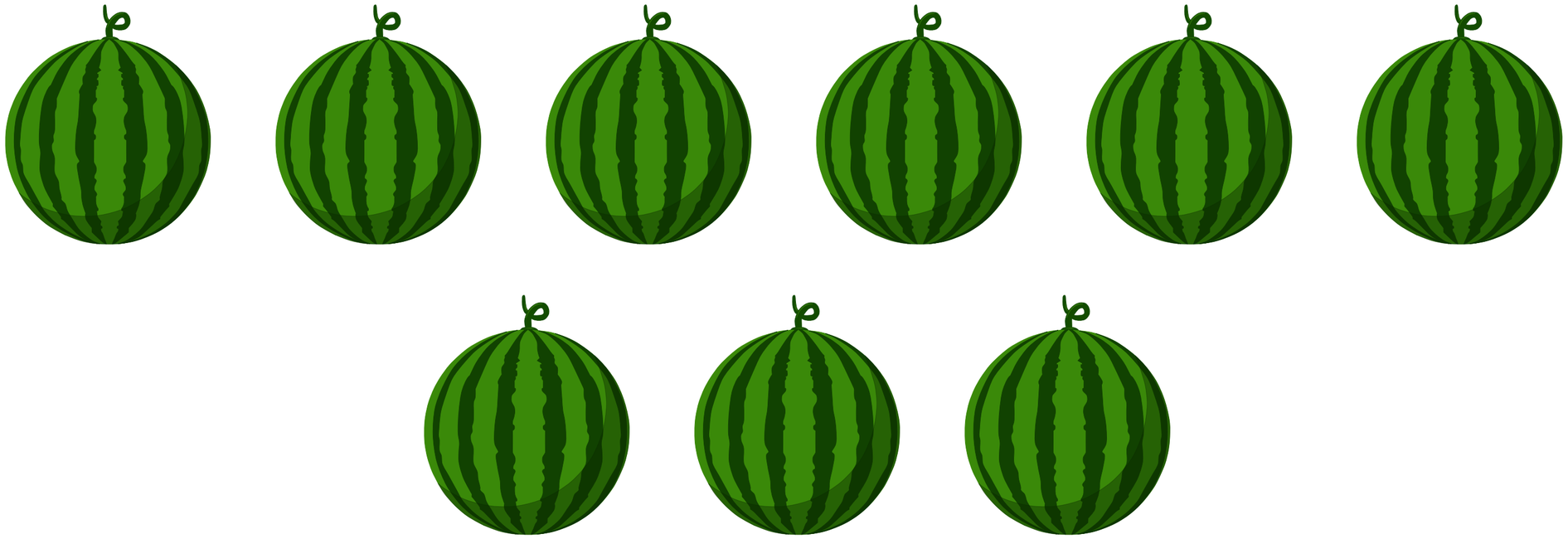

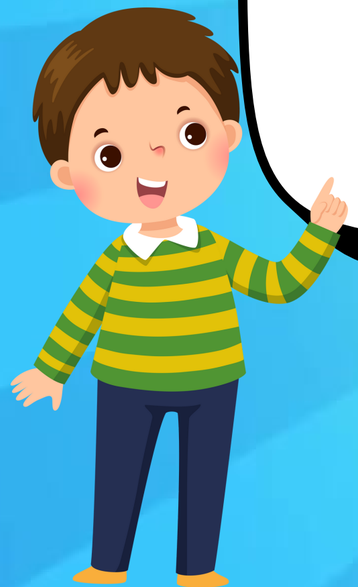

10

How many bananas you can see?

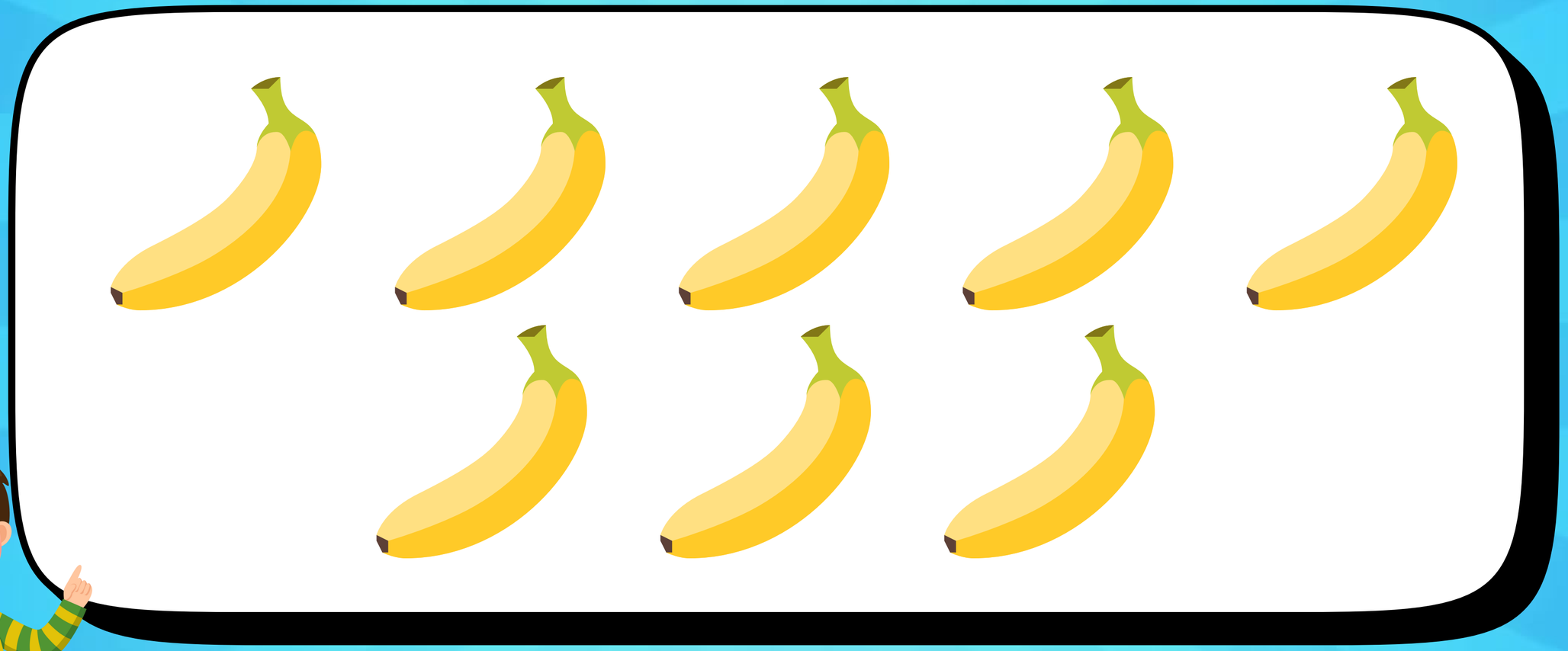

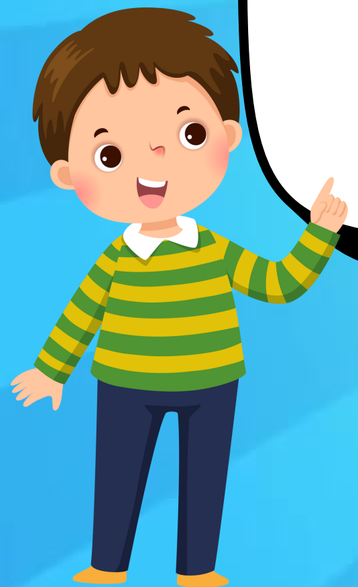

11

How many pomegranates you can see?

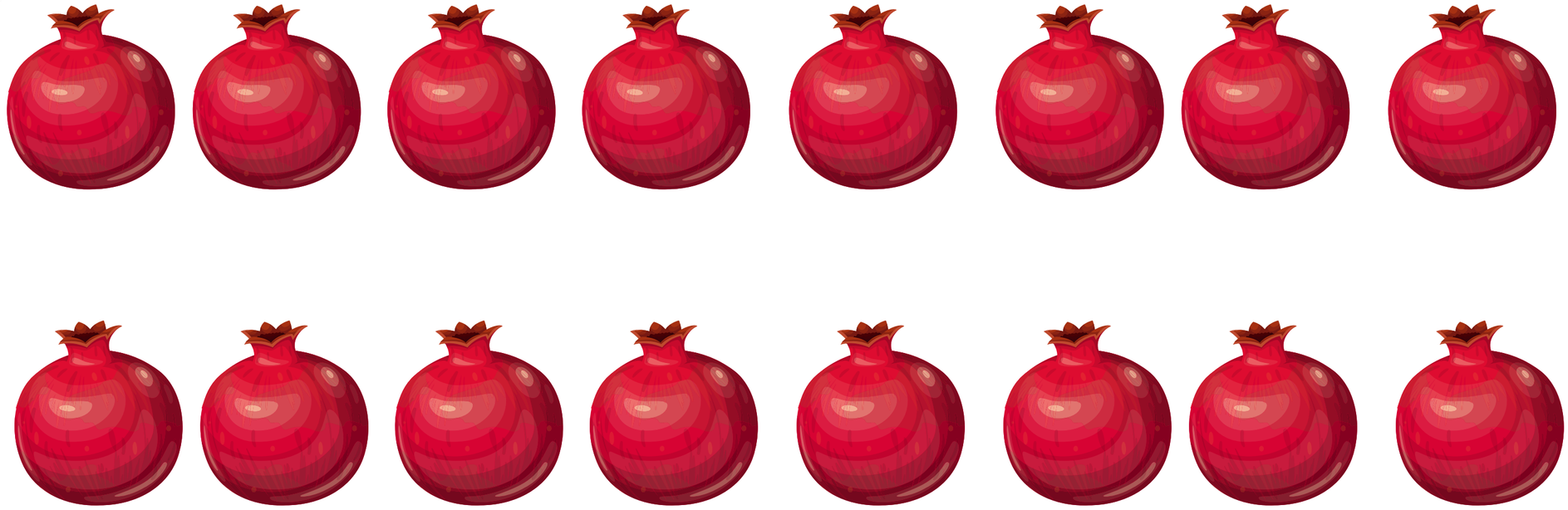

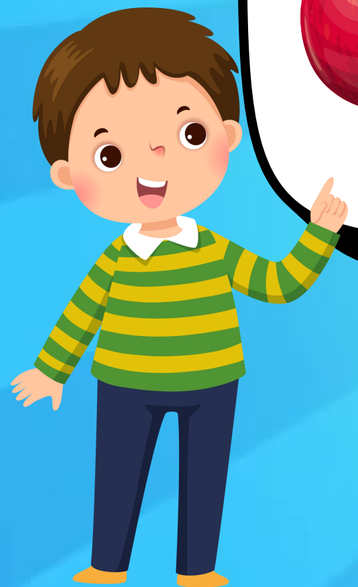

12

How many peaches you can see?

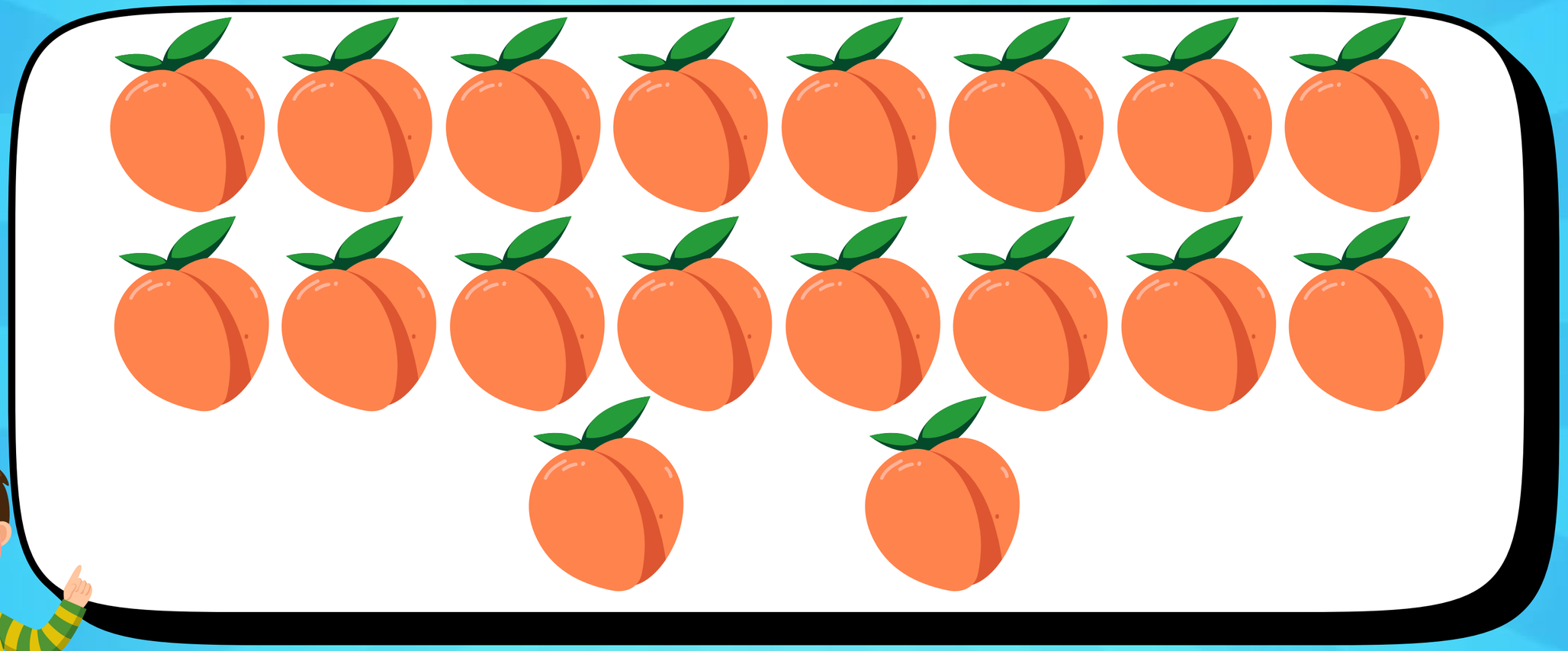

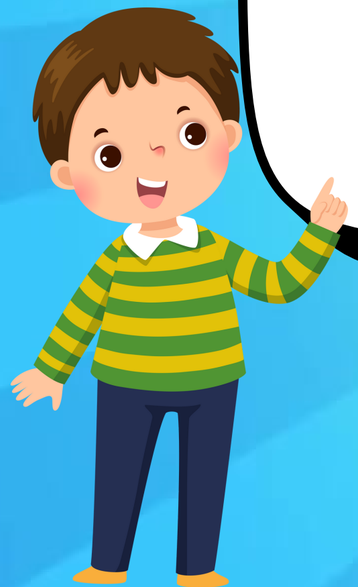

13

How many raspberries you can see?

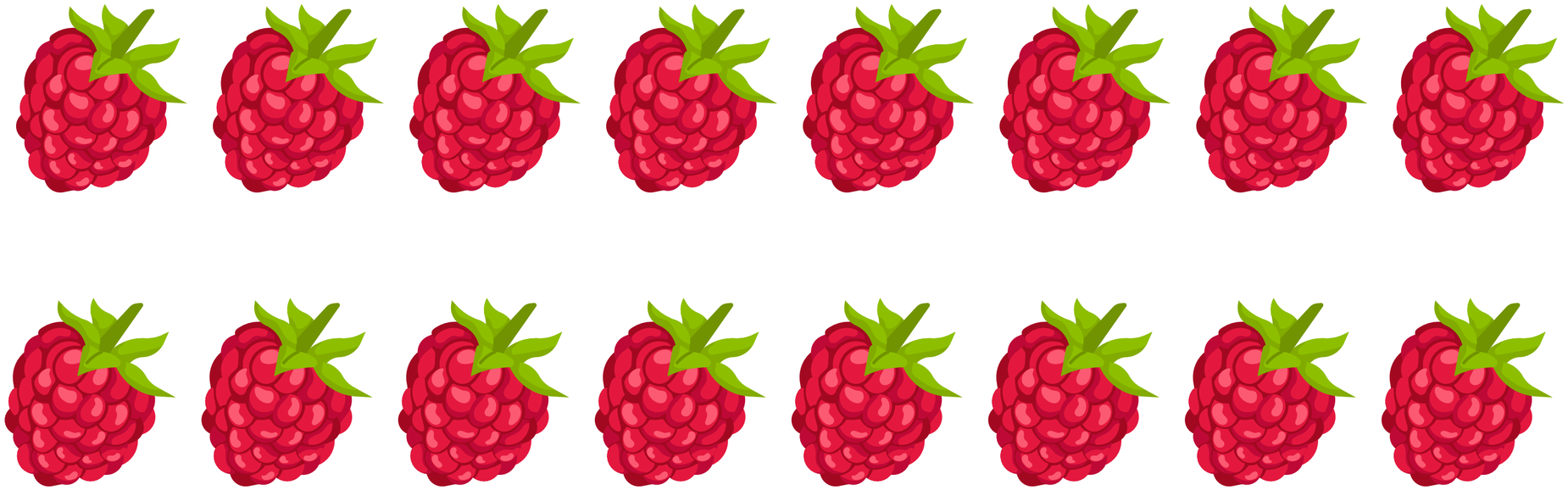

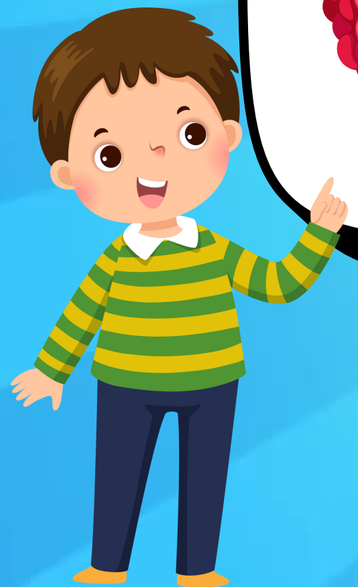

14

How many blackberries you can see?

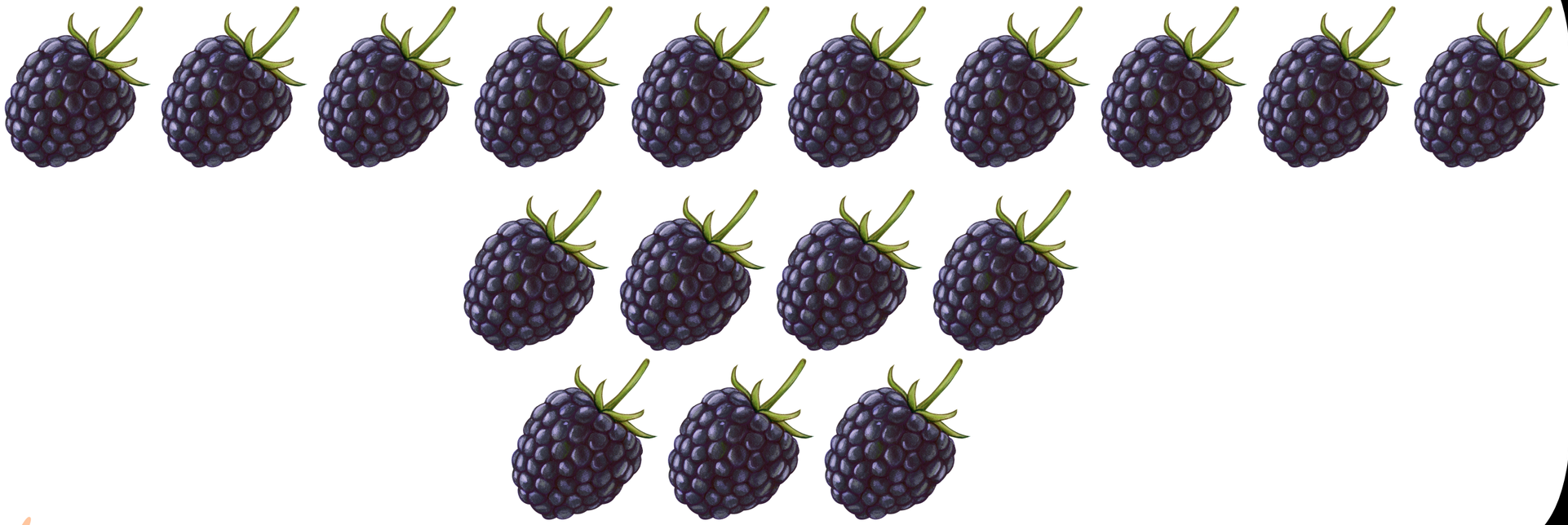

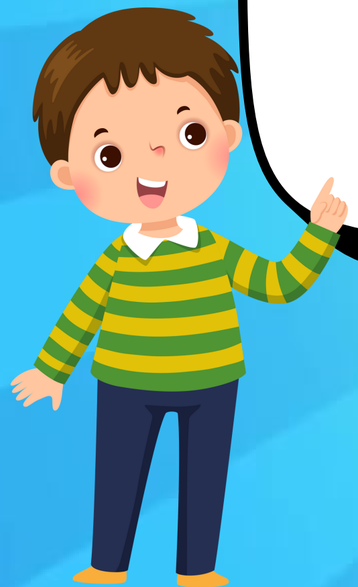

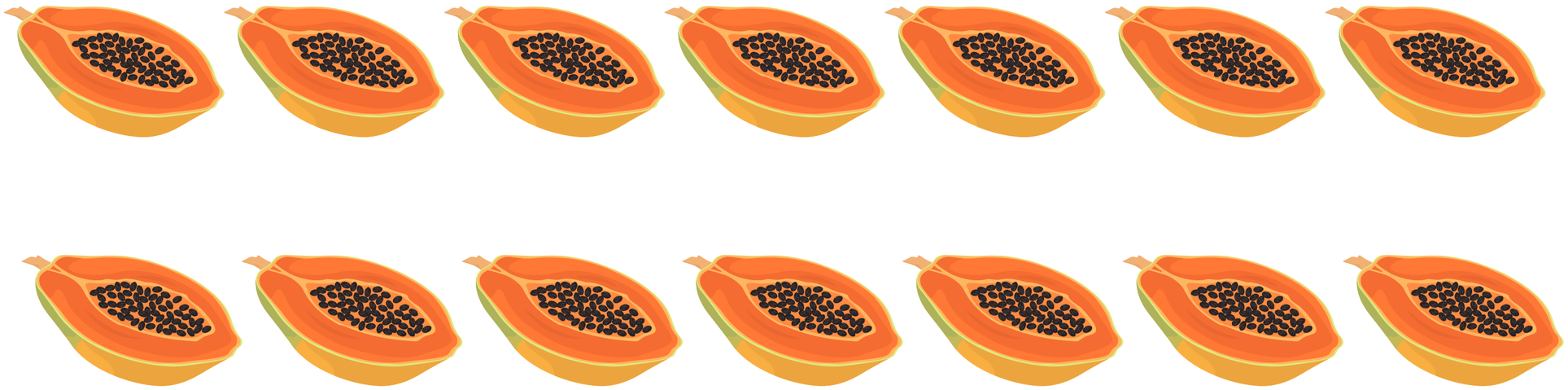

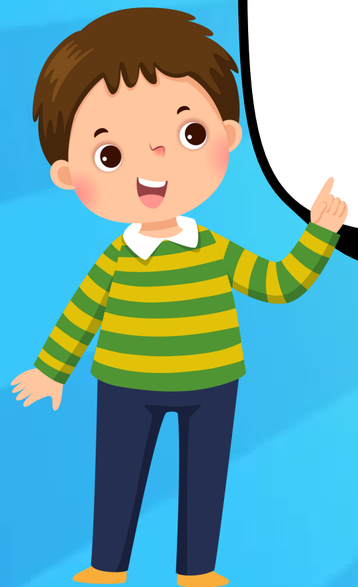

15

How many papayas you can see?

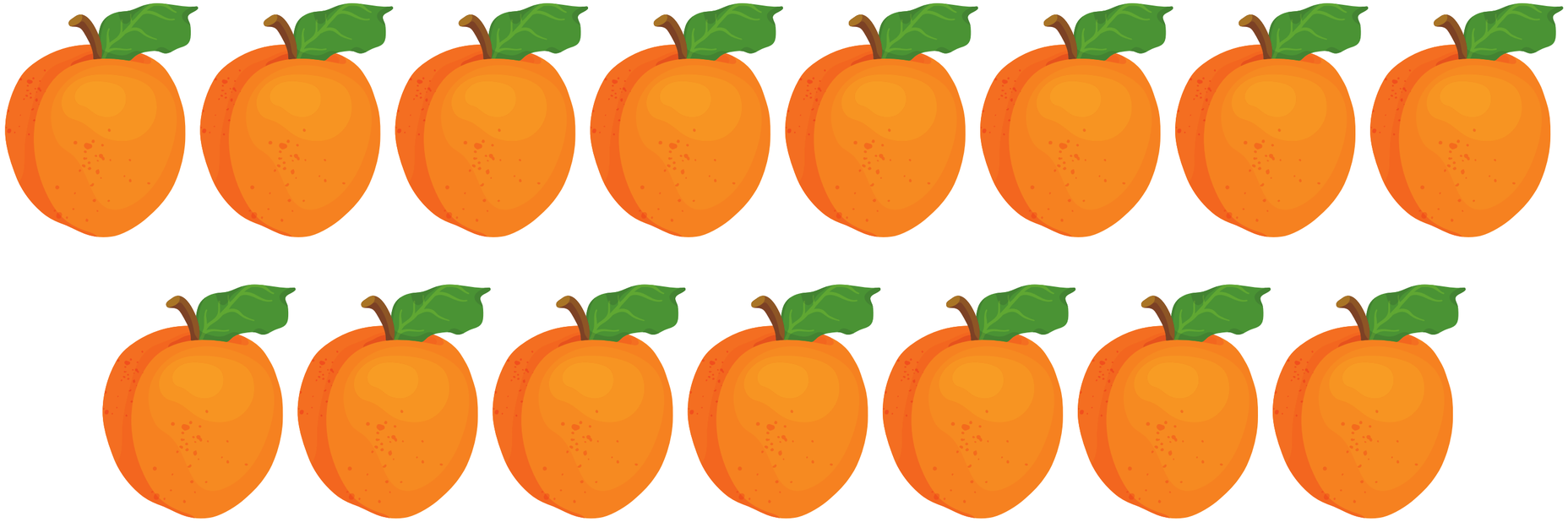

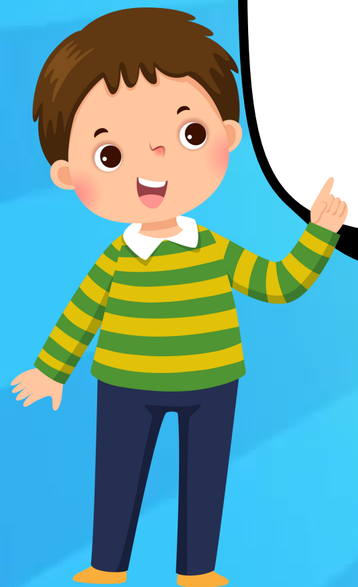

16

How many apricots you can see?

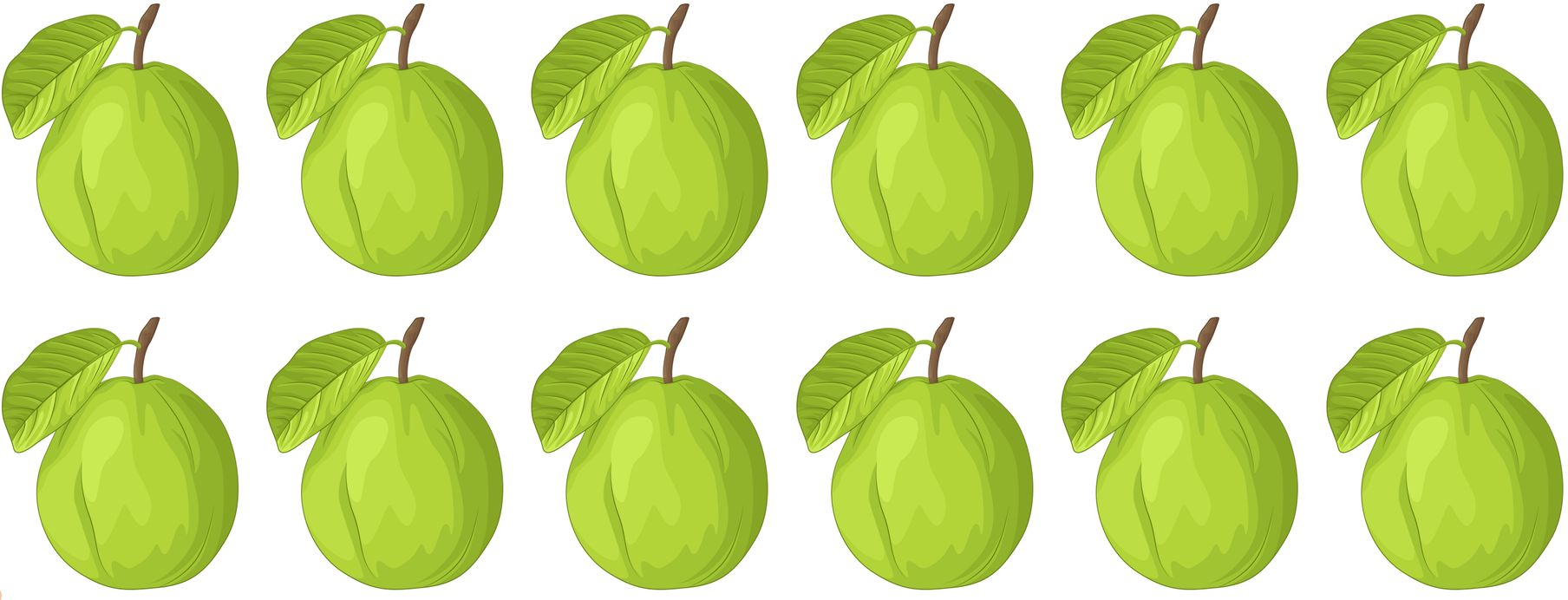

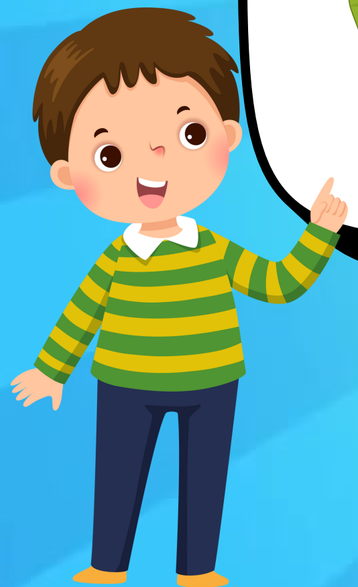

17

How many guavas you can see?

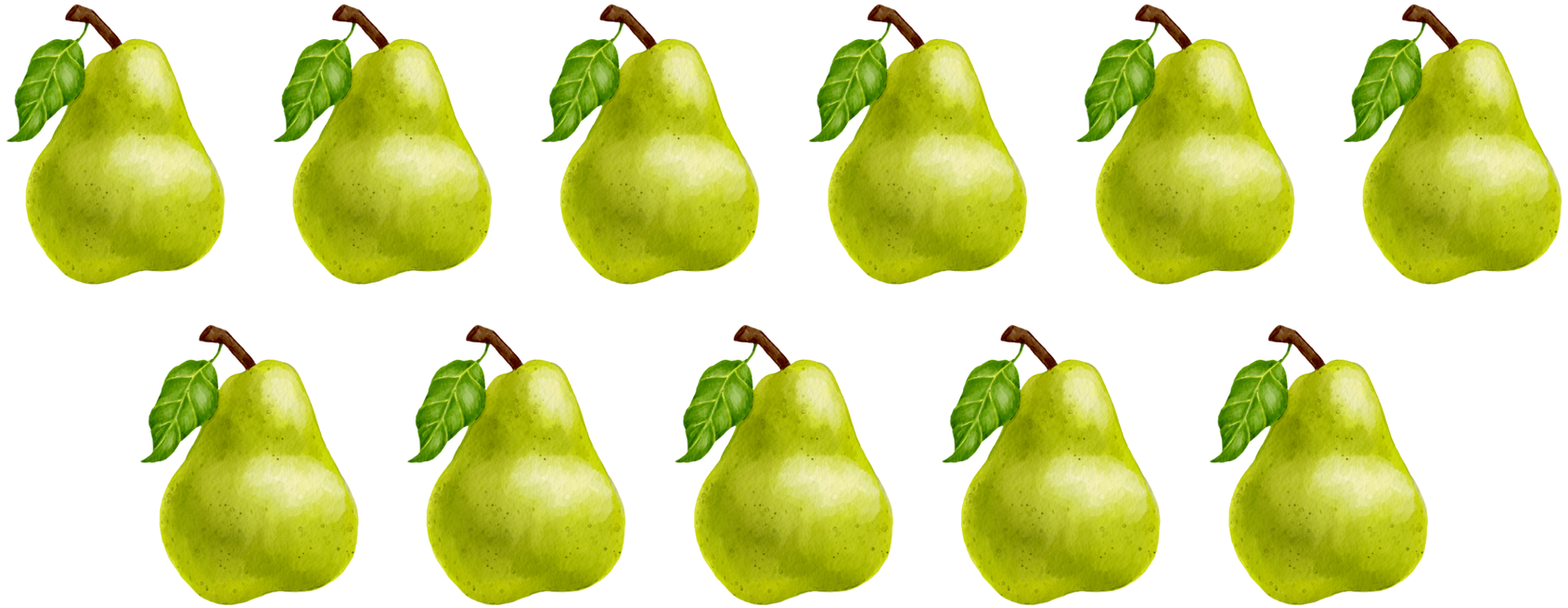

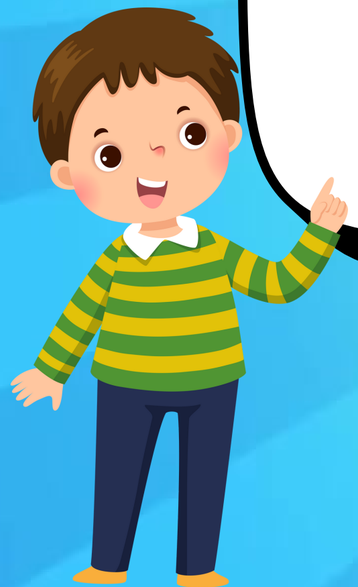

18

How many pears you can see?

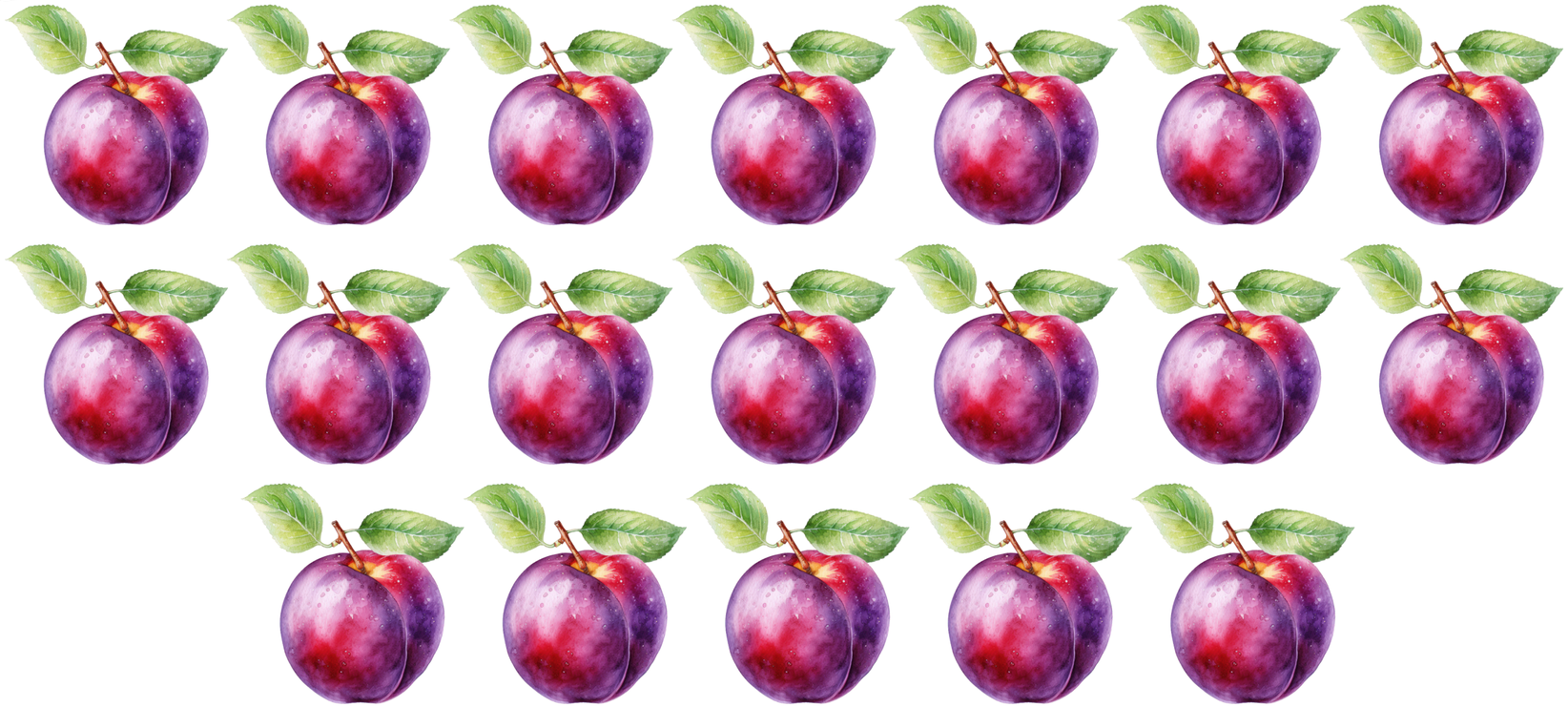

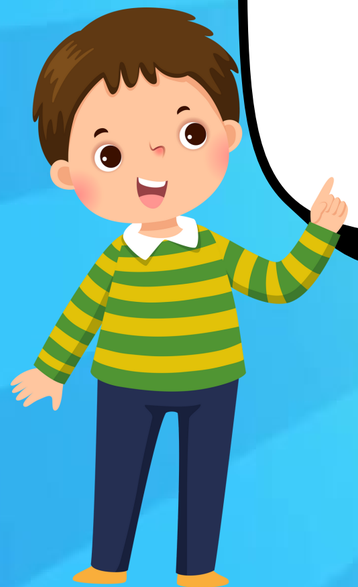

19

How many plums you can see?

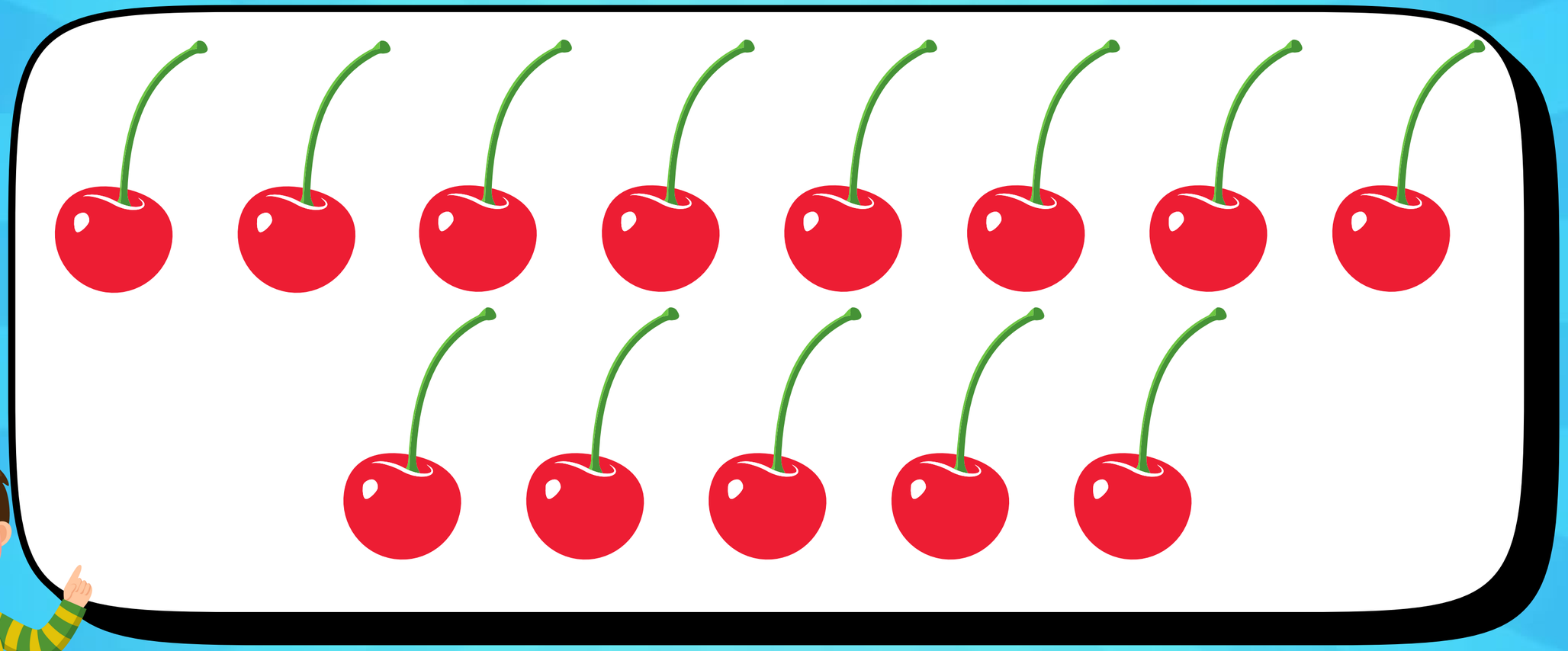

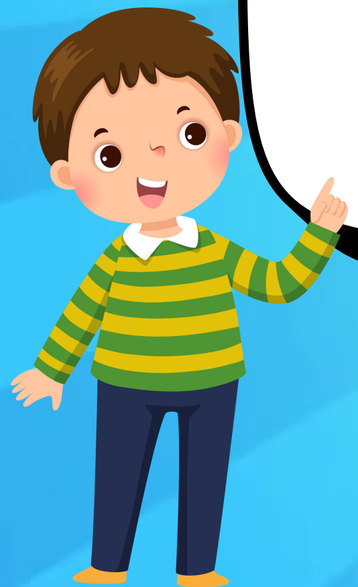

20

How many cherries you can see?